LIBRIS We know books

gama

MECANIC AUTO

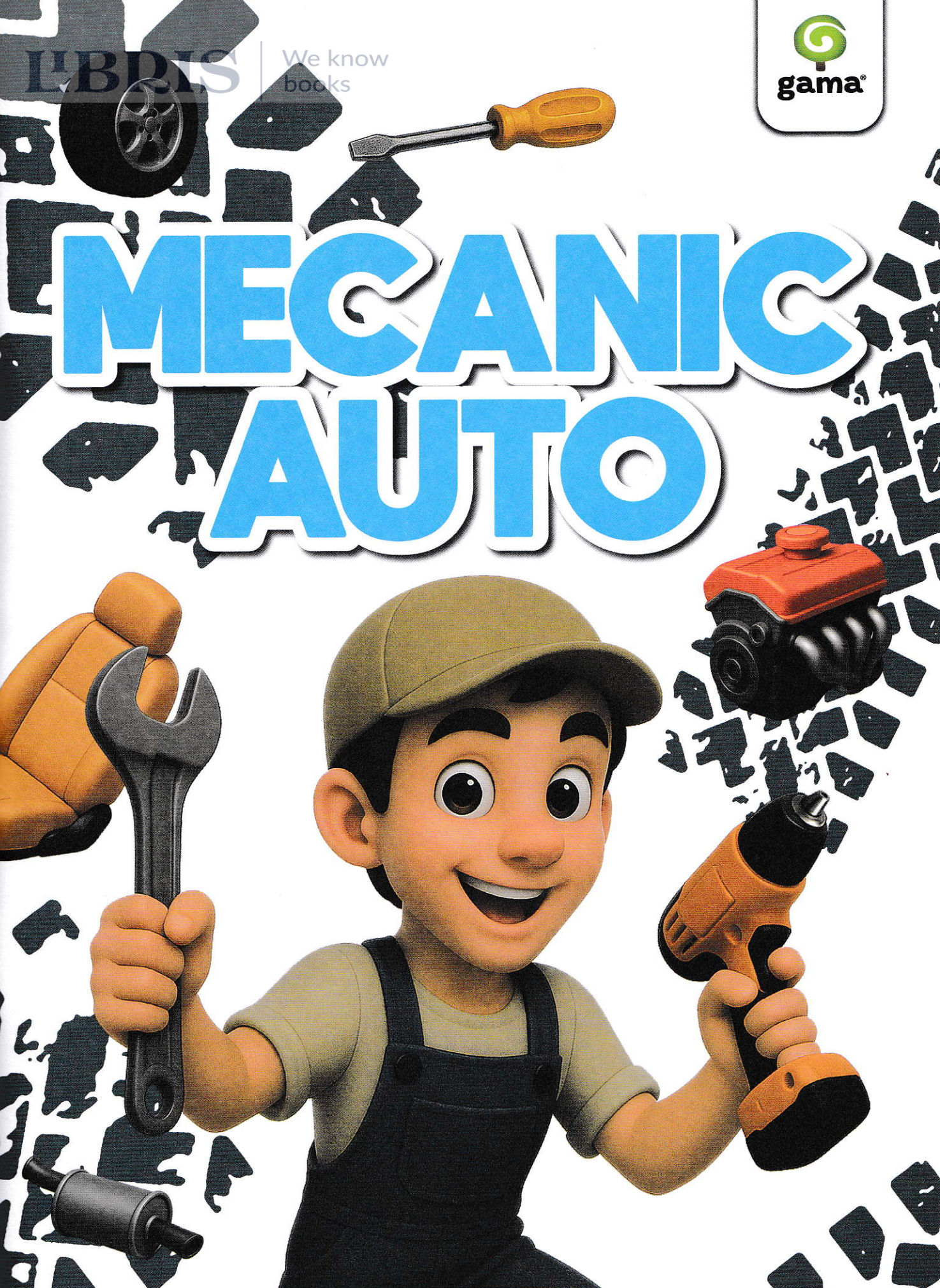

LIBRIS We know books

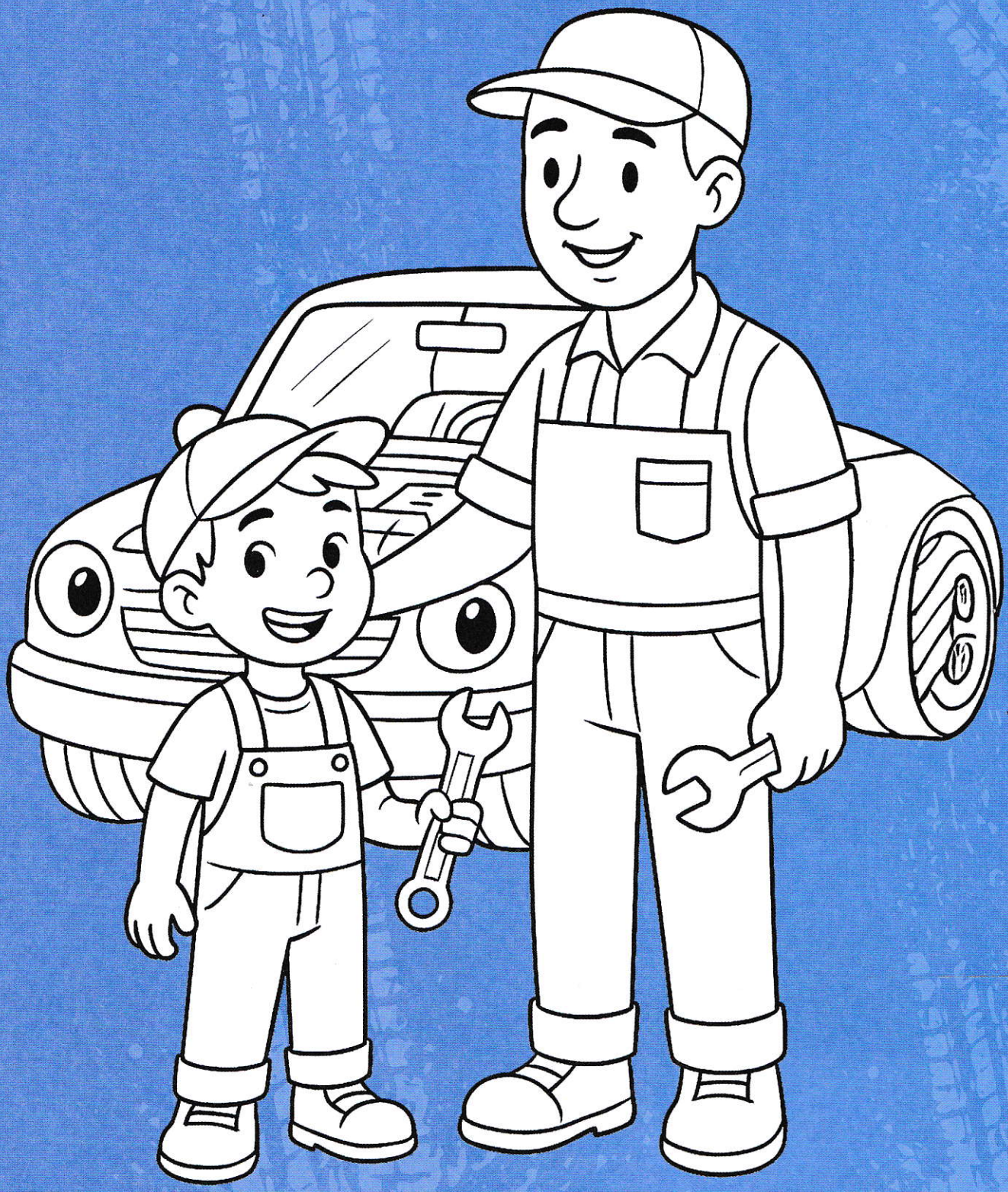

Colorează imaginea.

LIBRIS We know books

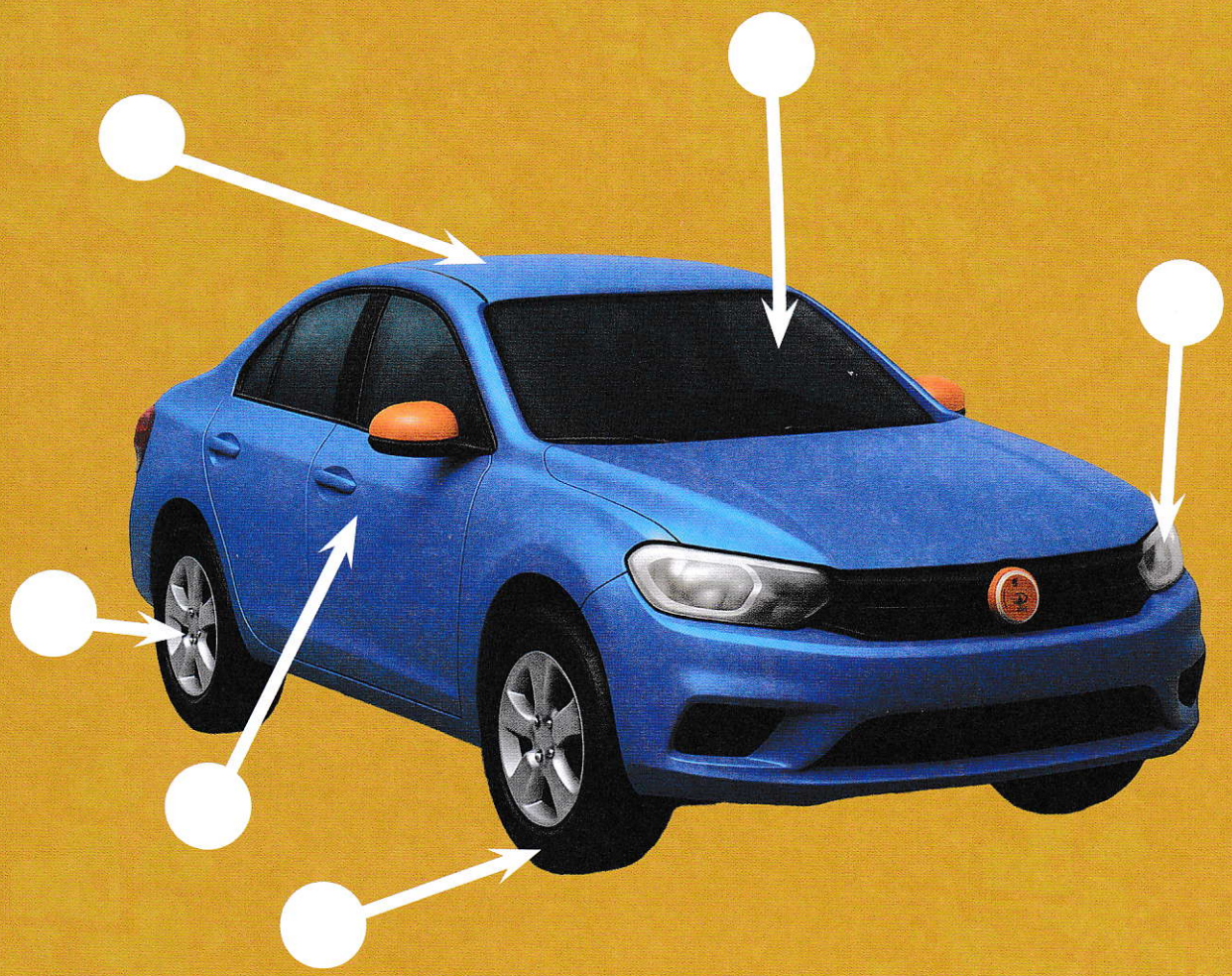

Cum se numesc părțile indicate ale mașinii?
Scrie numărul potrivit în buline.

1. portieră
2. parbriz
3. far
4. jantă
5. anvelopă
6. plafon exterior

LIBRIS

Cum se numește fiecare unealtă? Colorează corespunzător bulinele.

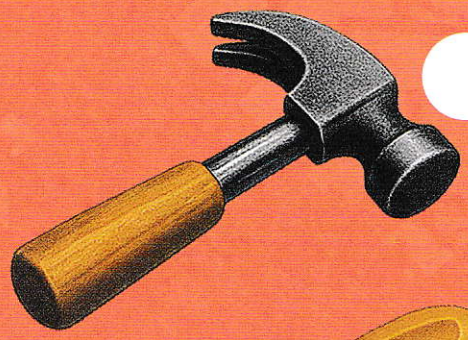

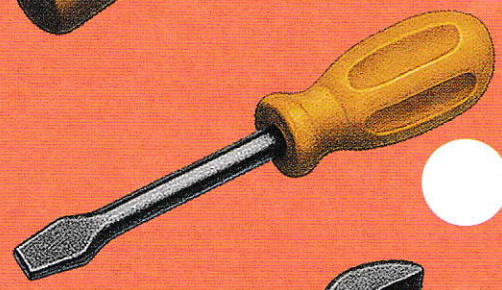

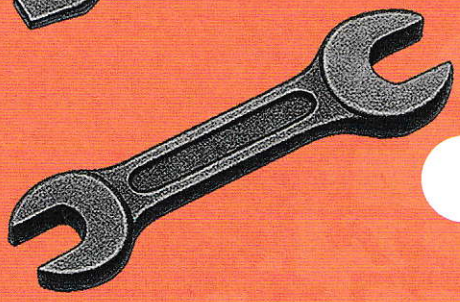

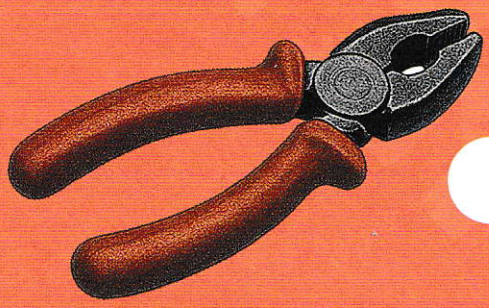

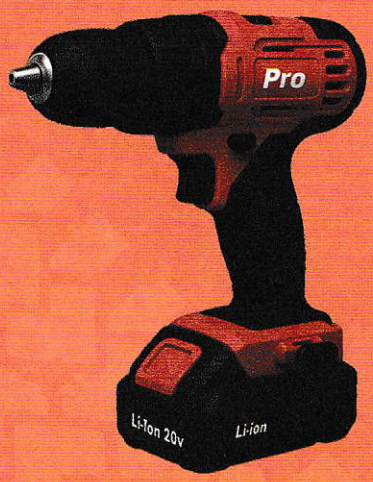

- **șurubelniță**
- **cheie fixă**
- **ciocan**
- **autofiletantă**
- **clește patent**

LIBRIS | Web books

Colorează modelele preferate.

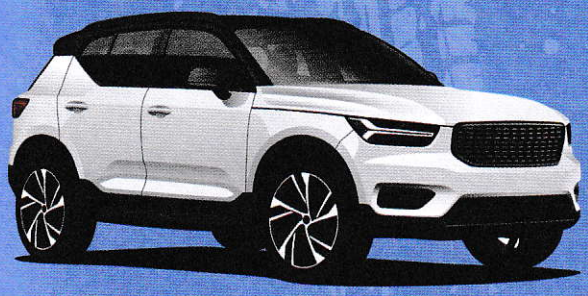

SUV

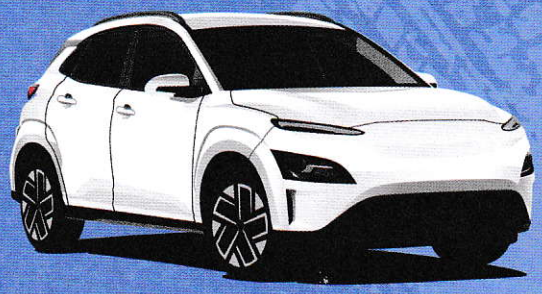

CROSSOVER

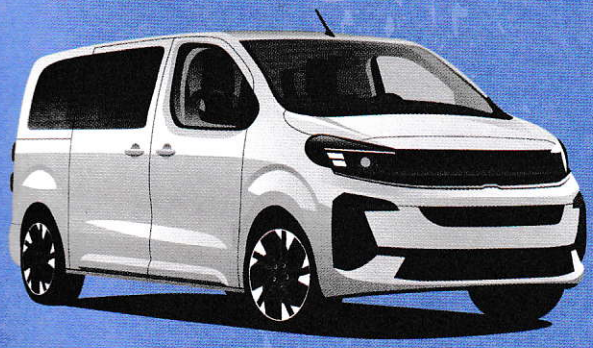

DUBĂ

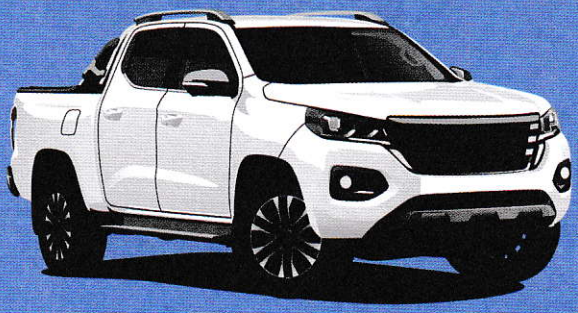

CAMIONETĂ

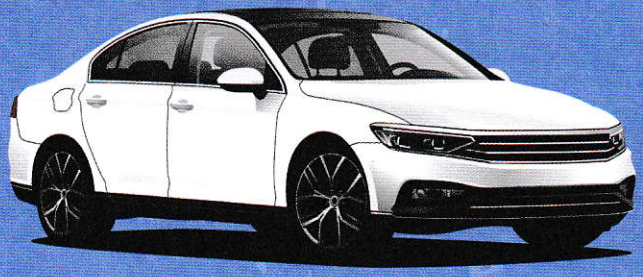

SEDAN

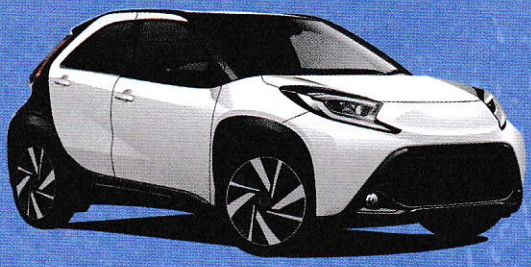

MICRO

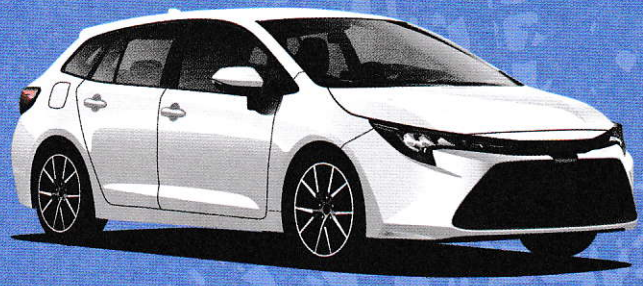

BREAK

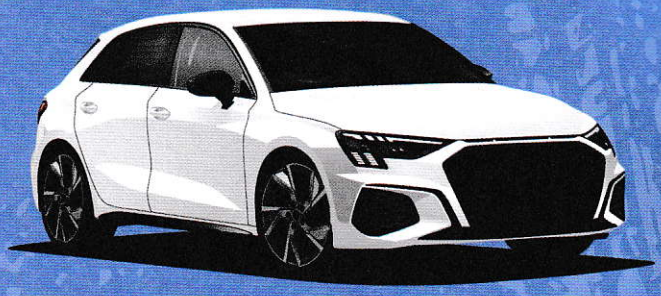

HATCHBACK

LIBRIS | Vezi books

Cum ar arăta atelierul tău auto ideal? Desenează-l!